i.learn
Δε γράφεις... κλικάρεις!

ΕΠΑΝΑΛΗΠΤΙΚΟ ΔΙΑΓΩΝΙΣΜΑ

2ης Ενότητας

ΟΝΟΜΑ: .....

ΗΜΕΡΟΜΗΝΙΑ: .....

ΒΑΘΜΟΣ: ..... **ΠΑΡΑΤΗΡΗΣΕΙΣ:** .....

https://www.i-learn.gr

Α. Μέτρησε τα αντικείμενα και κύκλωσε το σωστό αριθμό.

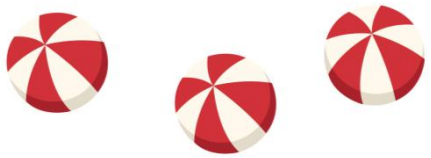	2 3 6
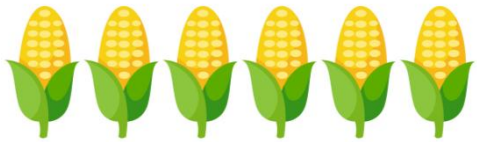	7 6 4
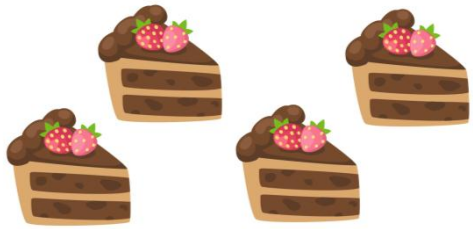	1 4 5
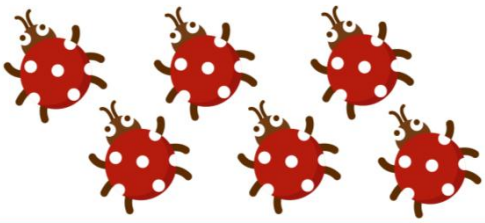	7 3 6
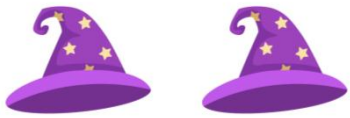	2 9 8
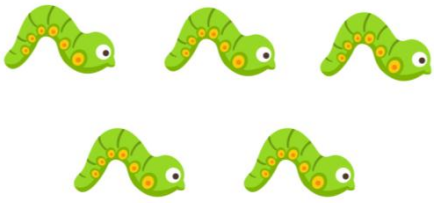	4 5 1

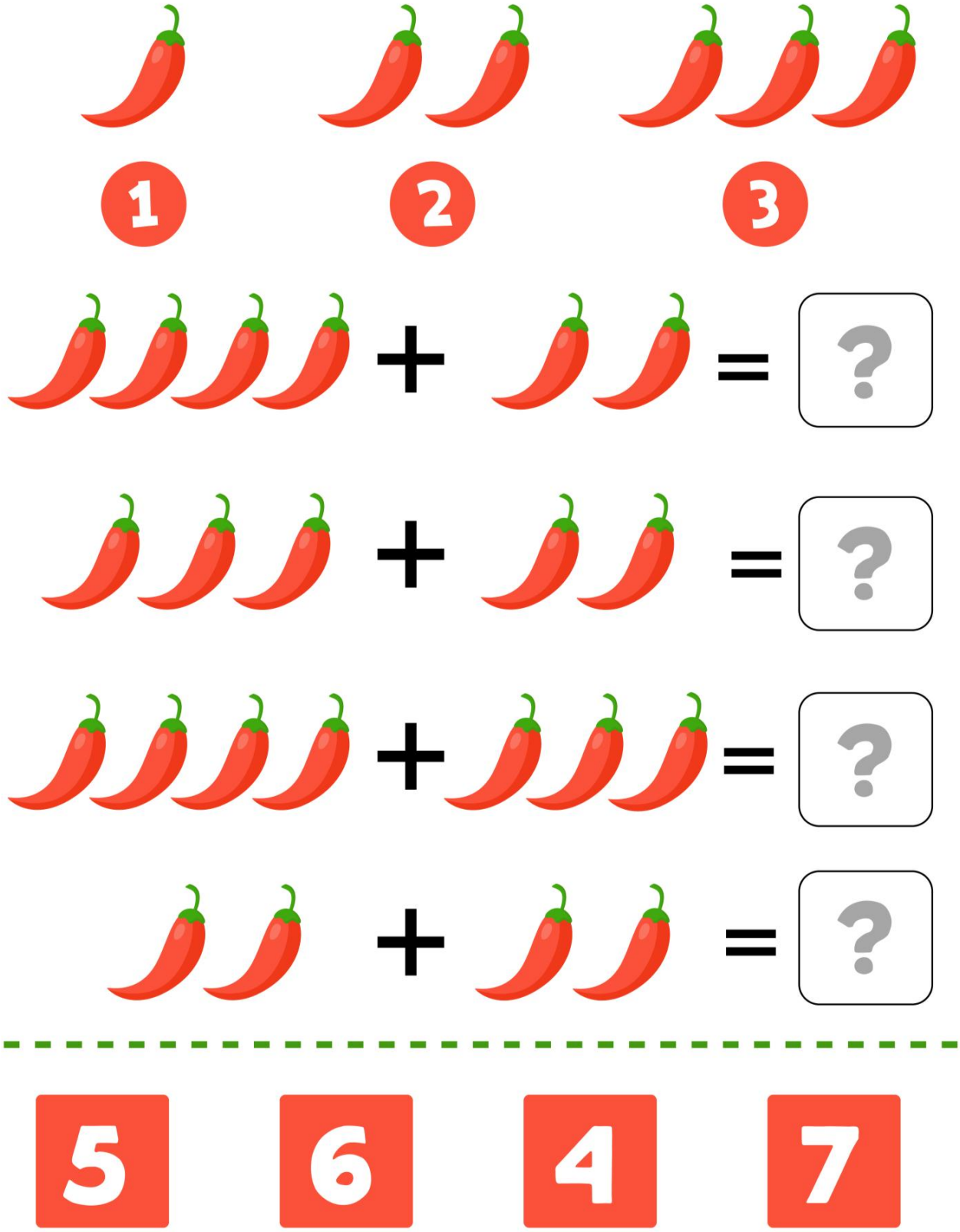

Β. Κόψε και κόλλησε το σωστό αποτέλεσμα.

Γ. Χρωμάτισε τόσα όσα σου δείχνει ο αριθμός.

2

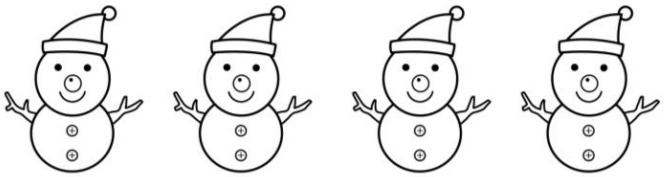

1

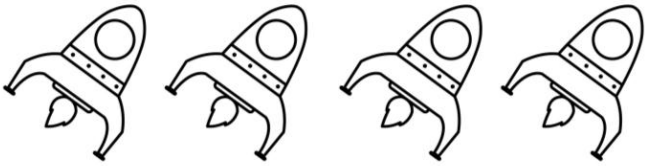

3

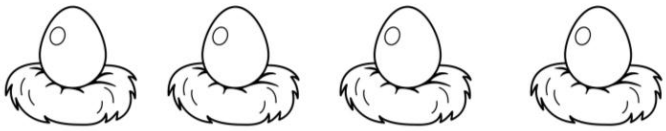

5

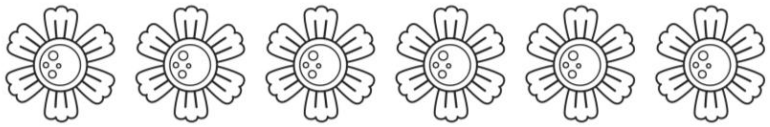

9

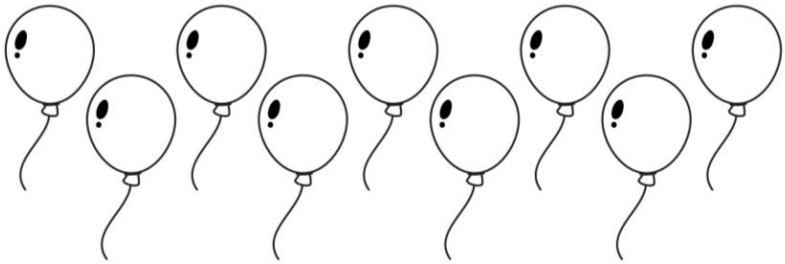

4

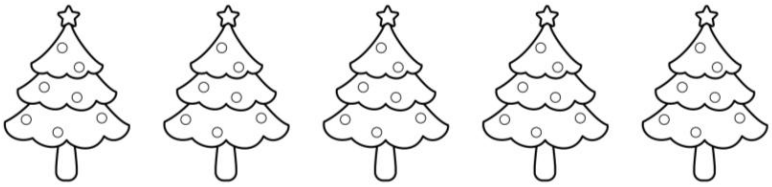

10

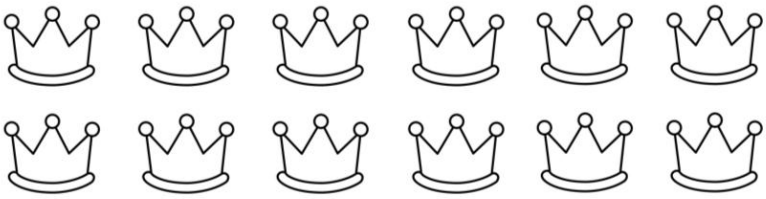

Δ. Συμπλήρωσε τις κουκίδες που λείπουν.

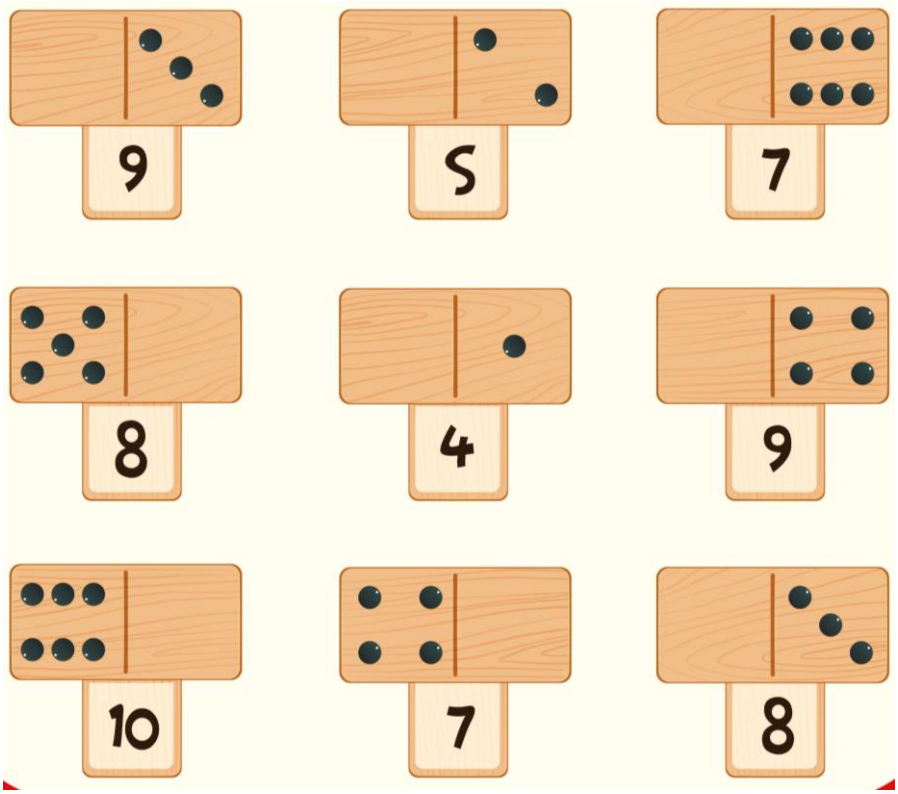

Ε. Ένωσε με μια γραμμή.

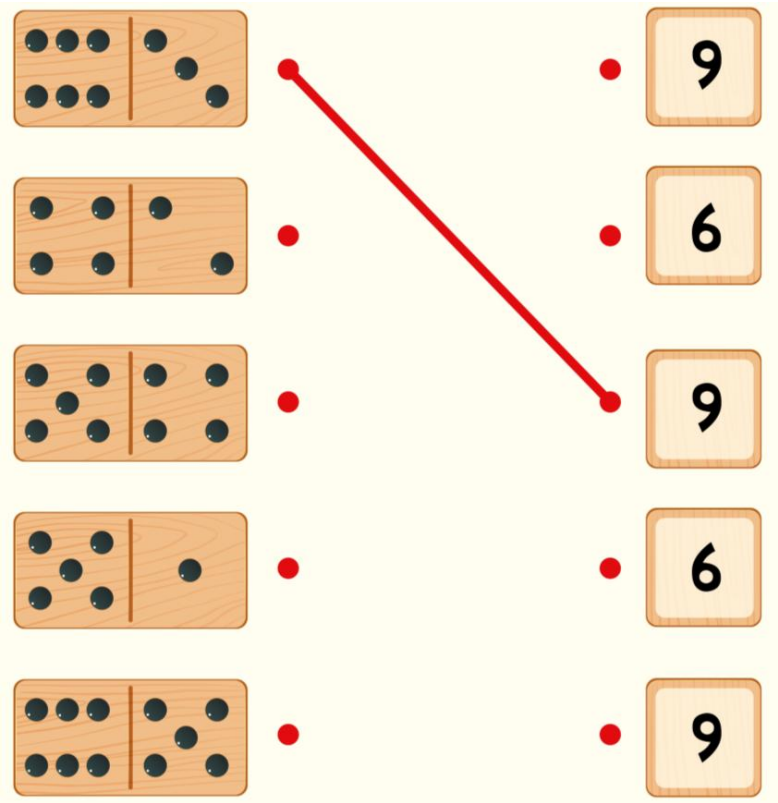

Στ. Μέτρησε και γράψε τον αριθμό μέσα στο κουτάκι.

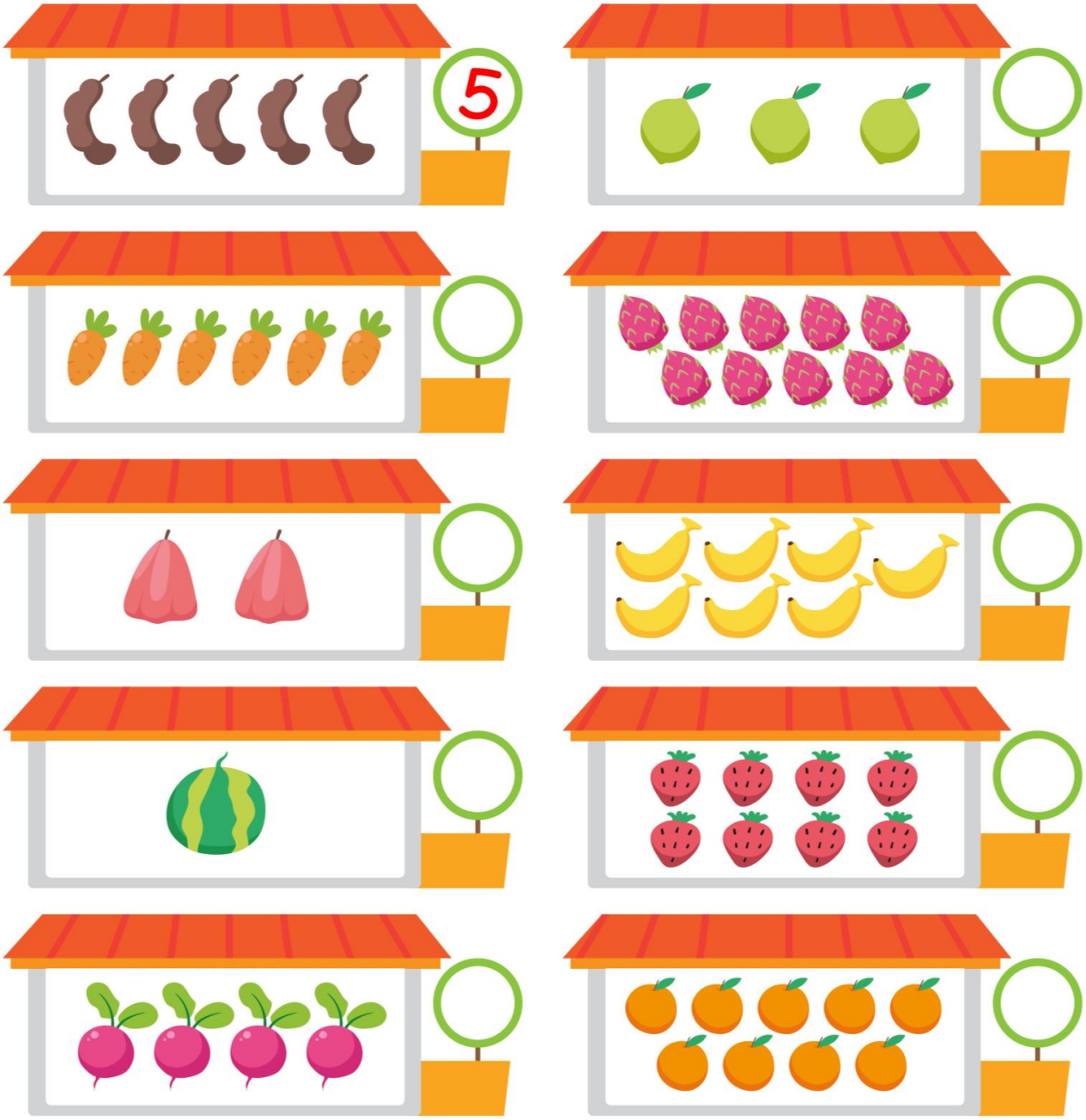

Ζα. Γράψε τους αριθμούς.

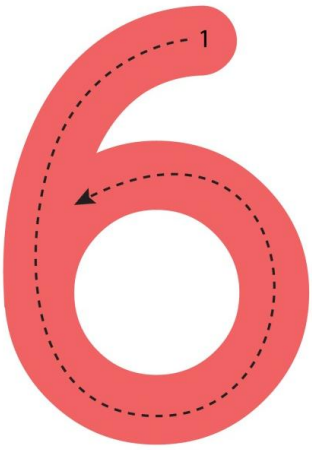

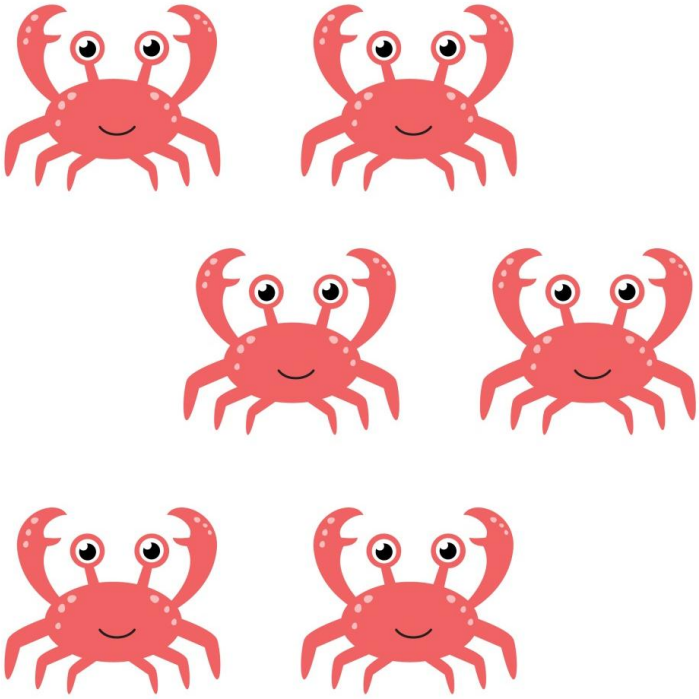

6 6 6 6 6 6

6 6 6 6 6 6

6 6 6 6 6 6

6 6 6 6 6 6

i.learn
Δε γράφεις... κλικάρεις!
https://www.i-learn.gr

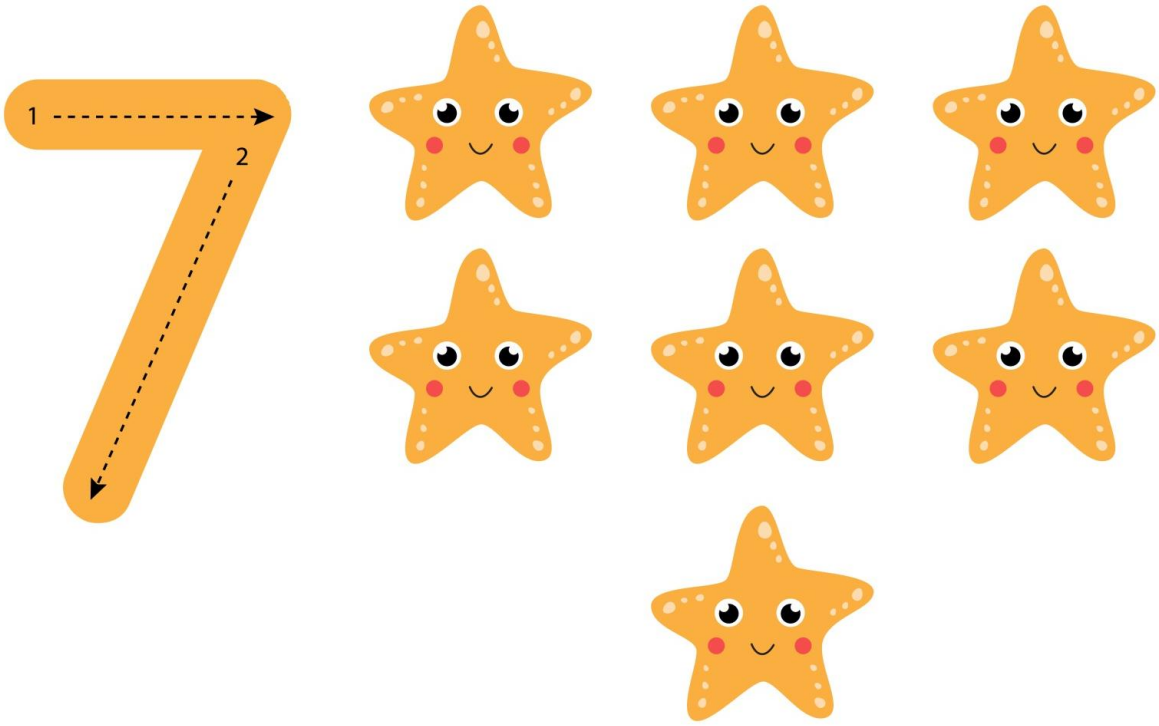

Ζβ. Γράψε τους αριθμούς.

7 7 7 7 7 7

7 7 7 7 7 7

7 7 7 7 7 7

7 7 7 7 7 7

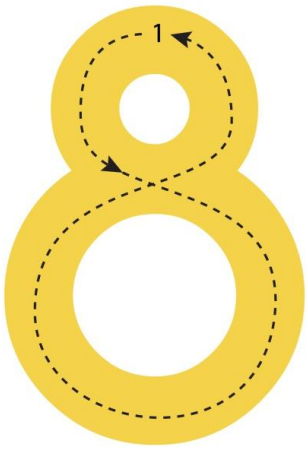

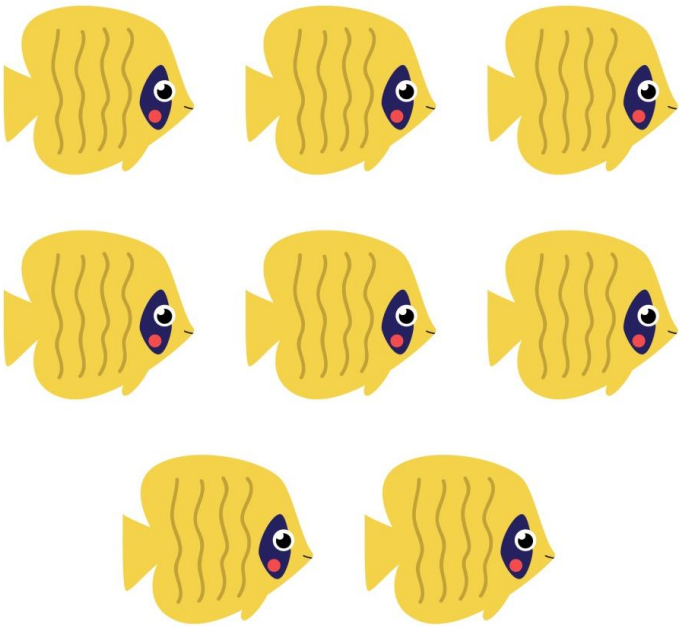

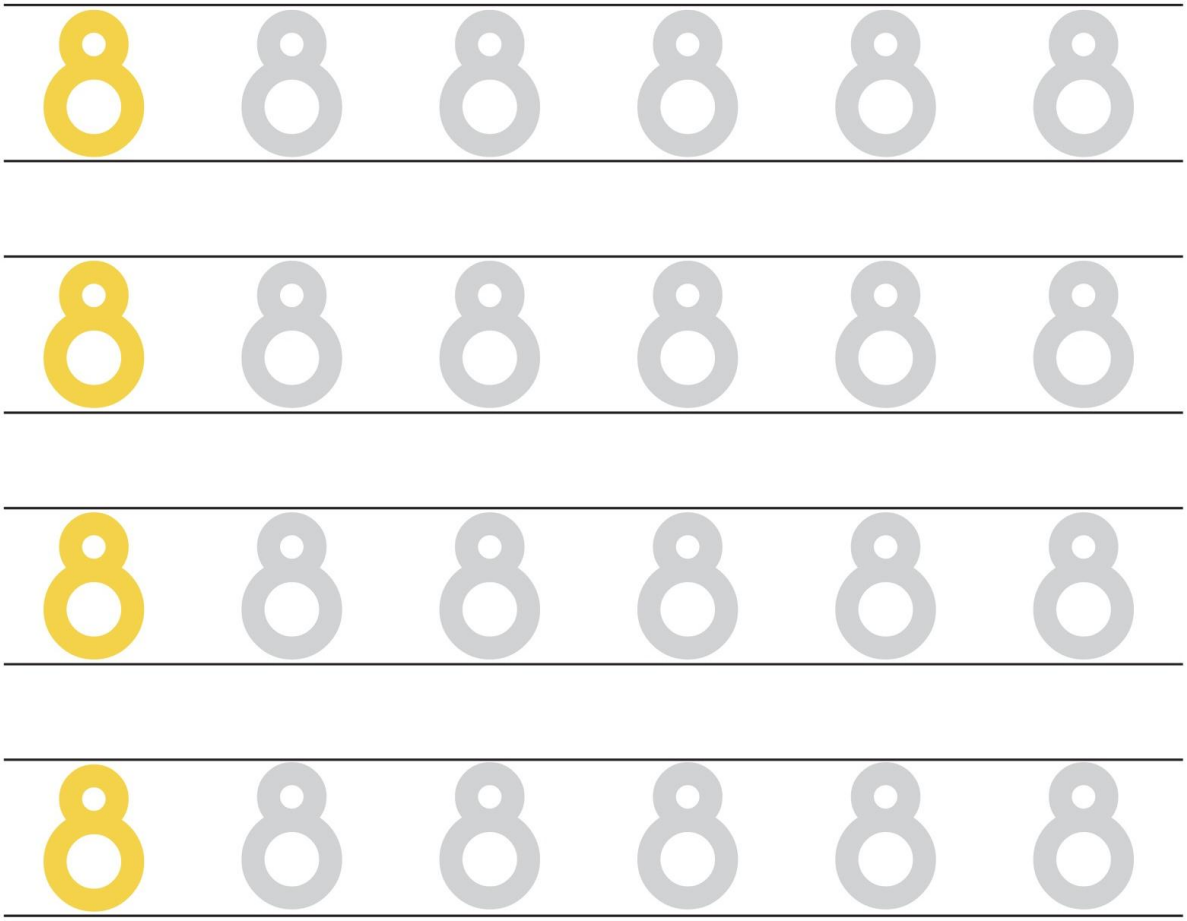

Ζγ. Γράψε τους αριθμούς.

i.learn
Δε γράφεις... κλικάρεις!
https://www.i-learn.gr

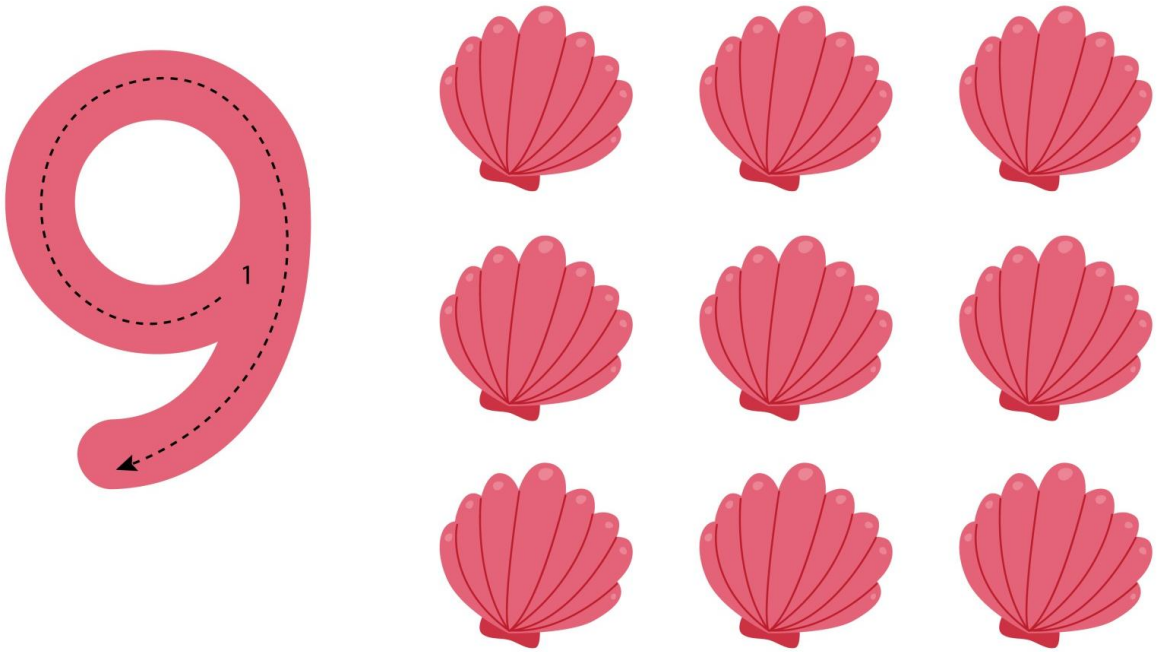

Ζδ. Γράψε τους αριθμούς.

9 9 9 9 9 9

9 9 9 9 9 9

9 9 9 9 9 9

9 9 9 9 9 9

i.learn
Δε γράφεις... κλικάρεις!
https://www.i-learn.gr

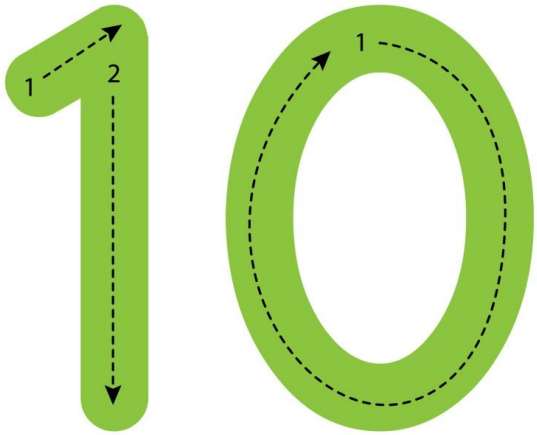

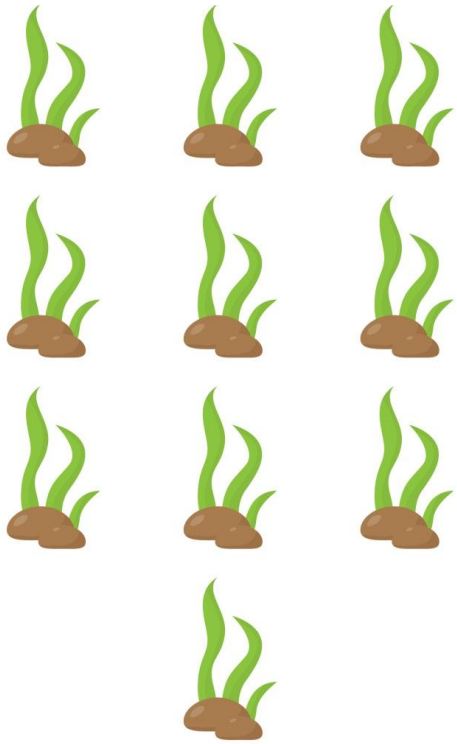

Ζε. Γράψε τους αριθμούς.

10 10 10 10 10

10 10 10 10 10

10 10 10 10 10

10 10 10 10 10

Η. Αντιστοίχισε τα σωστά.

3. 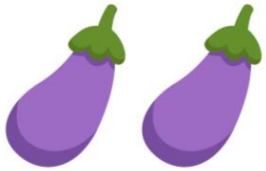

5. 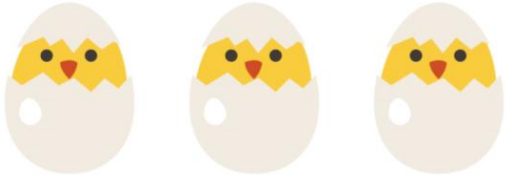

2. 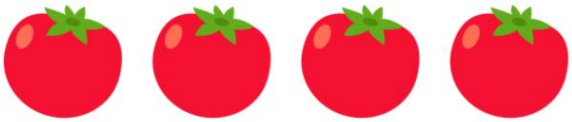

6. 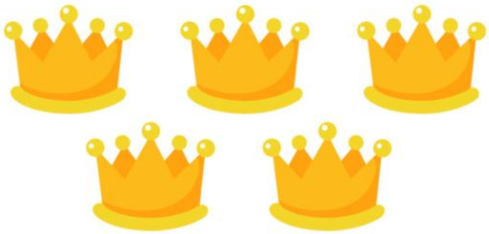

4. 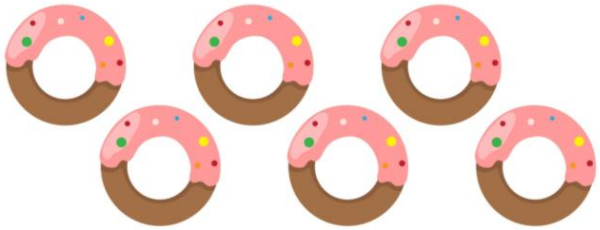

Θ. Αντιστοίχισε τα σωστά.

8.

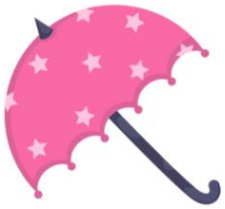

9.

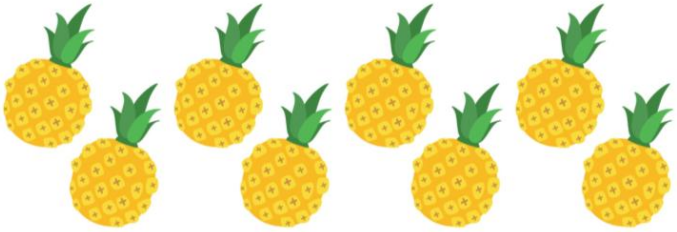

1.

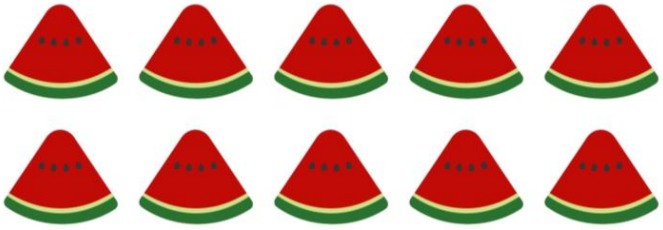

10.

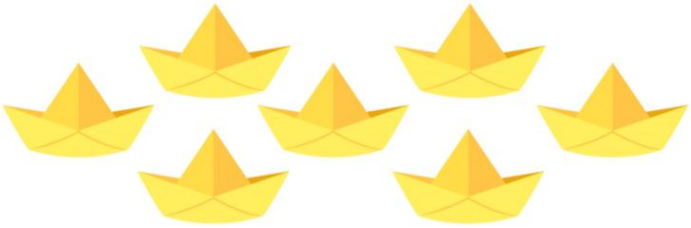

7.

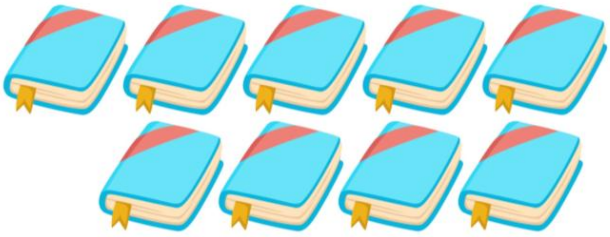